SMILES N SKILLS

MATHEMATICS WORKSHEET

DIVISION FOR BEGINNERS

DO AS DIRECTED –

Q 1)

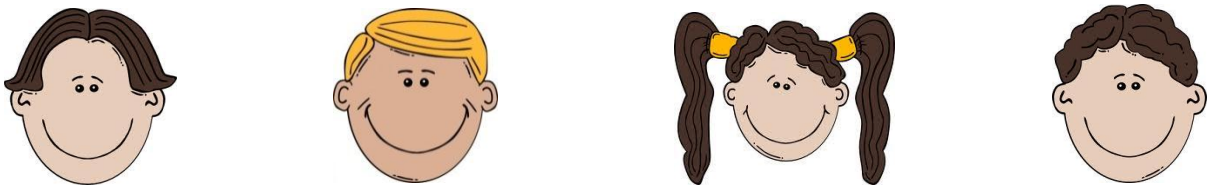

There are four children and 16 balls. Draw equal number of balls each child should get within the box given below.

Q 2)

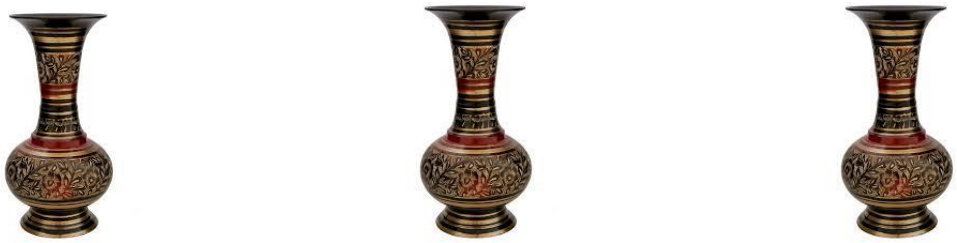

There are 21 flowers and 3 vases. Draw equal number of flowers to be kept in each vase.